1. NALOGA

A) IZRAČUNAJ IN NARIŠI, KAR MANJKA.

5 + 6 = ...

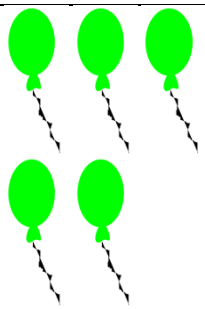	+	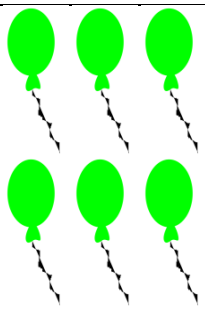	=	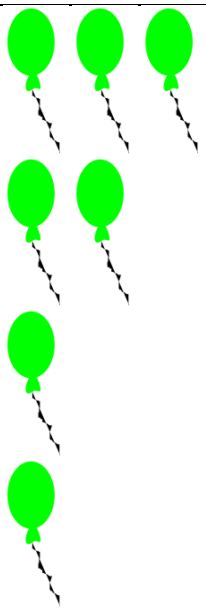

7 + 8 = ...

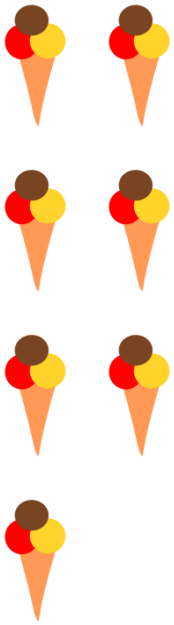	+	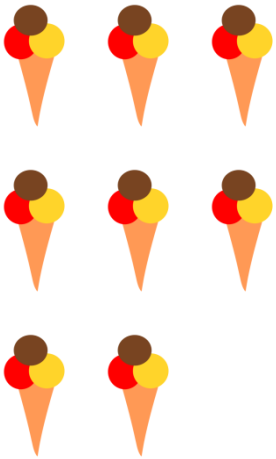	=	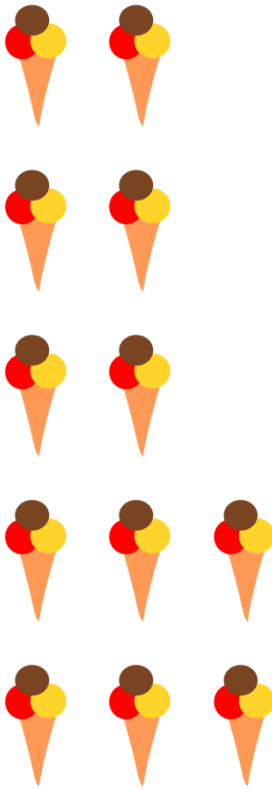

B) IZRAČUNAJ IN ODVZEMI TISTO, KAR JE ODVEČ.

15 – 7 = ...

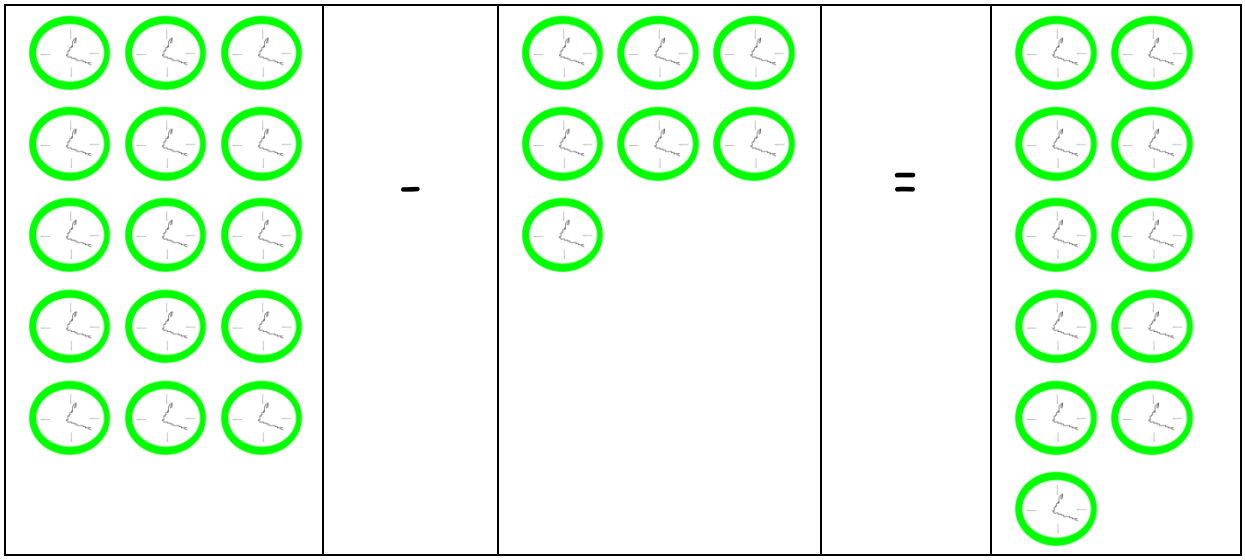

20 – 9 = ...

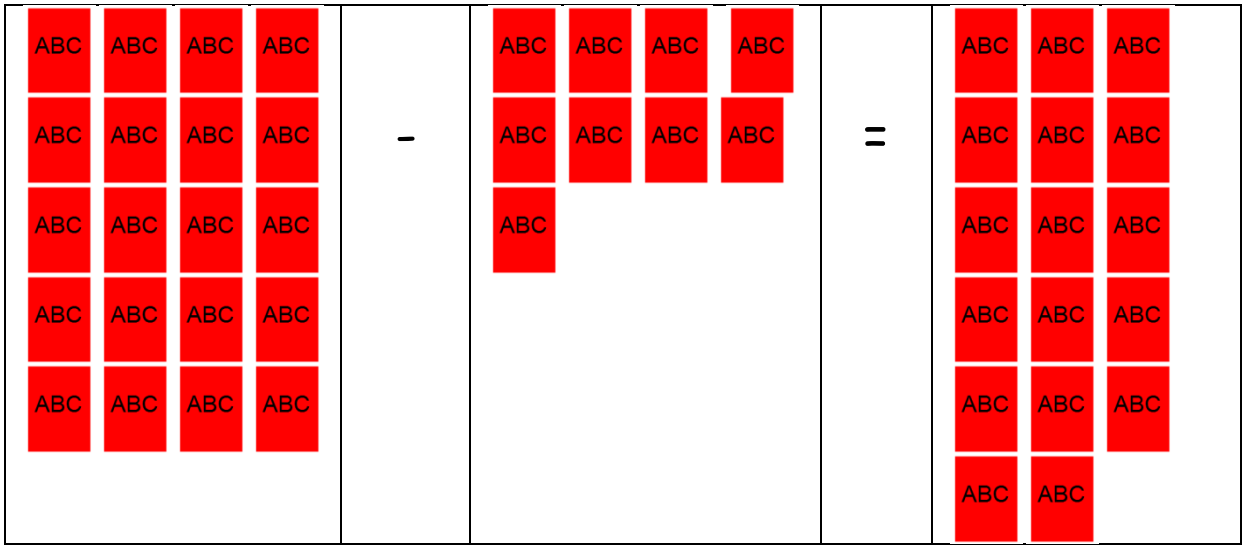

2. NALOGA

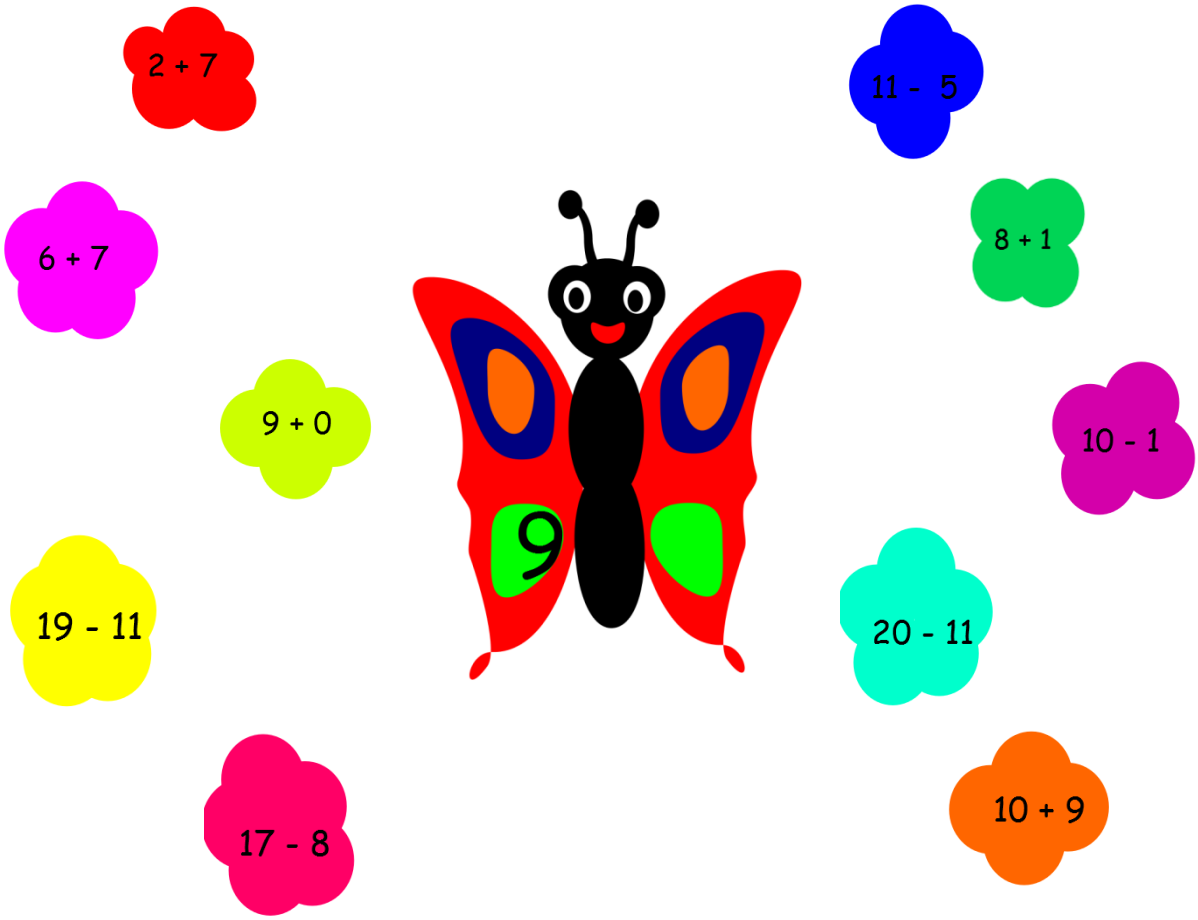

A) METULJ LAHKO PRILETI LE DO TISTIH ROŽIC, KI SKRIVAJO USTREZNO ŠTEVILKO. USTREZNA ŠTEVILKA SE SKIRVA NA LEVEM KRILU METULJA. POVEŽI, DA BO PRAV.

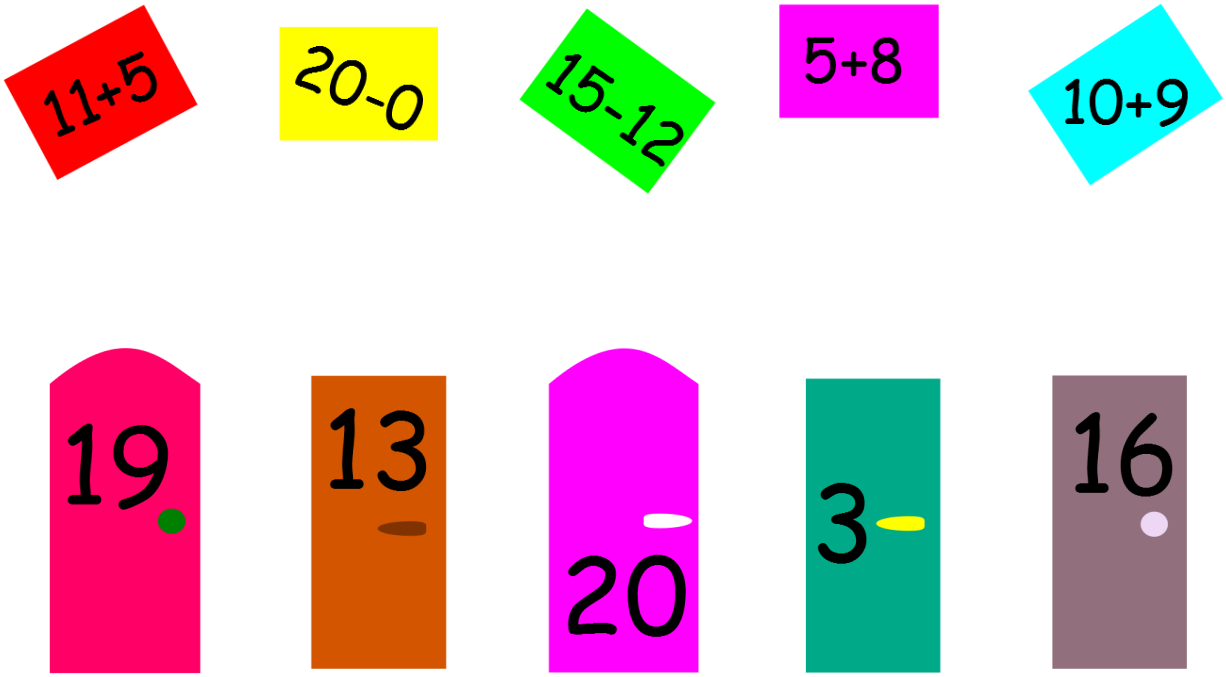

B) POŠTARJU POMAGAJ, DA BO RAZDELIL PISMA PRED VRATA HIŠE, KI IMAJO ENAK REZULTAT KOT JE NA PISMIH.